# 11 Fun at the Fair

## Favourite Colours

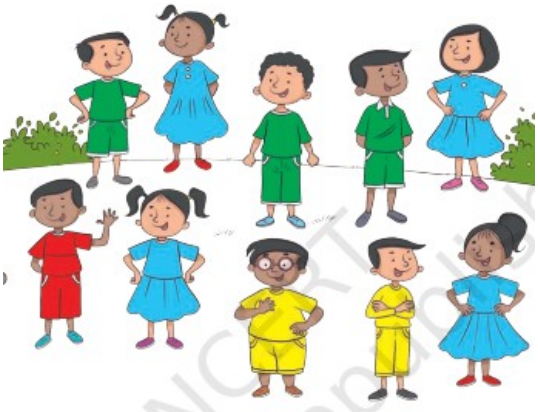

Look at the picture. Complete the table and fill in the blanks.

| Colours | Red | Green | Blue | Yellow |
|---|---|---|---|---|
| Number of Children | 1 | 3 | 4 | 2 |

A. The most liked colour is __Blue__.
B. The least liked colour is __Red__.
C. Yellow colour is liked more than __Red__.
D. __Blue__ colour is liked more than green.
E. __Yellow__ colour is liked less than __Green__.

## Picnic Day

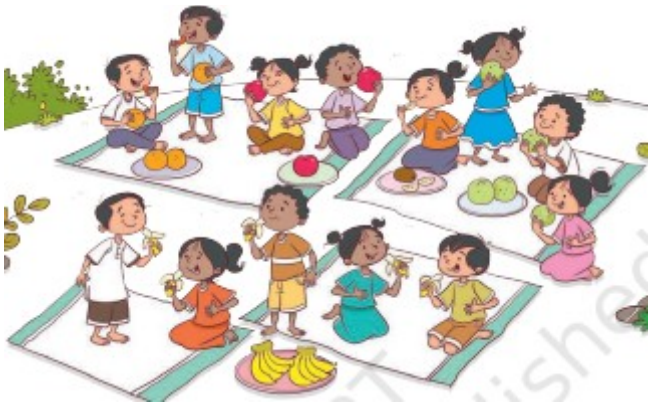

Children are having a fruit party. They are eating their favourite fruits.

Complete the table and fill in the blanks.

| Fruits | 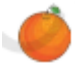 | 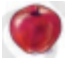 | 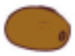 | 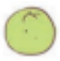 |
|---|---|---|---|---|
| Number of Children | 2 | 2 | 1 | 2 |

A. How many children are there in the picture? __13 Children__.

B. Number of children who like apples is __2__.

C. Most liked fruit is __Banana__.

D. Least liked fruit is __Kiwi__.

E. Number of children who like guava is **equal to** the number of children who like apple.

F. The number of children who like apple is **less than** the number of children who like banana.

G. The number of children who like orange **more than** the number of children who like kiwi.

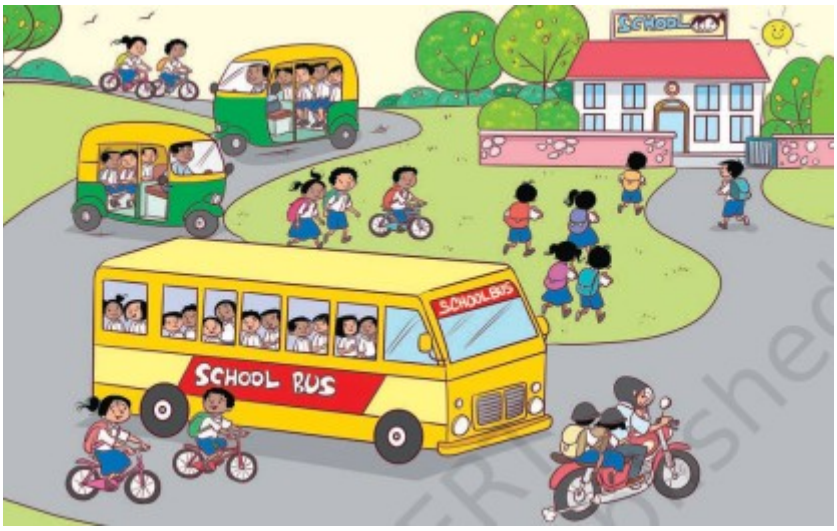

Discuss the picture and fill the table.

| Mode of coming to school | Number of students |
|---|---|
| 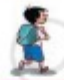 | 8 |
| 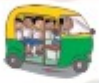 | 7 |
| 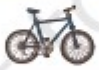 | 5 |
| 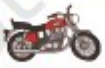 | 2 |
| 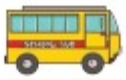 | 12 |

Read the table and draw faces (☺) in the chart given below to show the number of students coming to school by different modes. (☺ = 1 student)

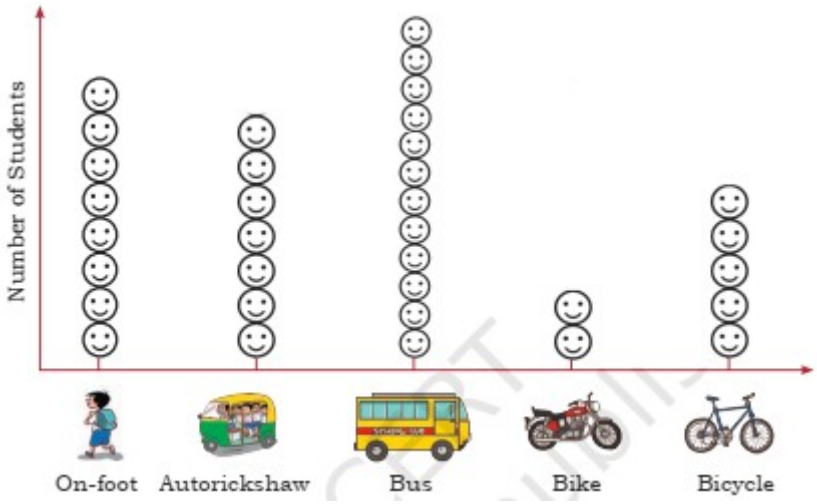

Look at the chart and fill in the blanks.

A. Most number of students come to school by __Bus__.
B. Least number of students come to school by __Bike__.
C. The number of students who come to school using bus is __more__ than the number of students who come using autorickshaw.
D. The number of students who come to school using bike is __less__ than the number of students who come using bicycle.
E. The number of students who come to school using __Bicycle__ is less than the number of students who come using __foot__.
F. The number of students who come to school using __autorickshaw__ is more than the number of students who come using __Bicycle__.

## Games we Play

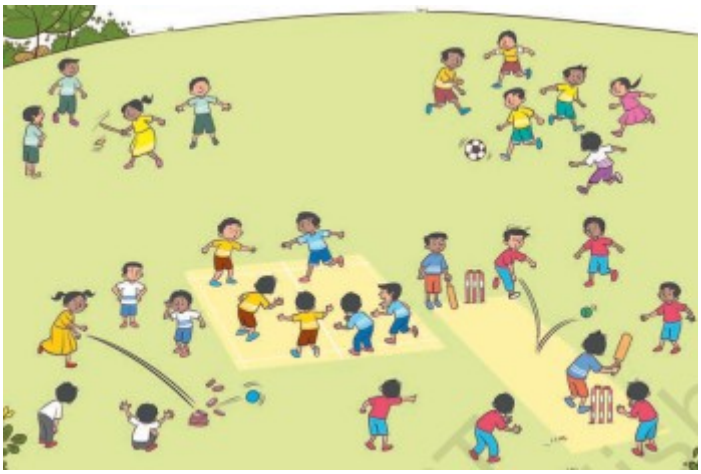

## Let us Do

Look at the picture and fill the table.

| Games | Number of Students |
|---|---|
| 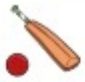 | 8 |
| 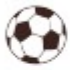 | 6 |
| 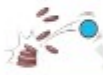 | 5 |
| 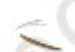 | 4 |
| 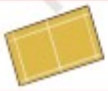 | 6 |

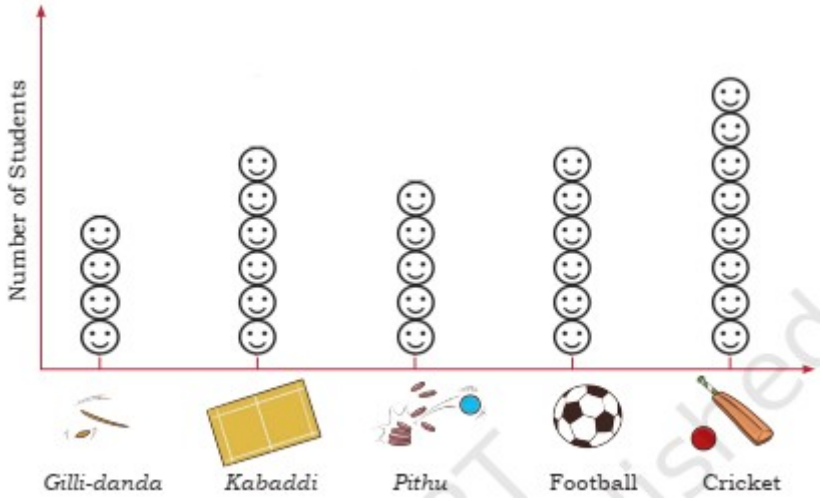


A. The most liked game is __Cricket__.

B. The least liked game is __Gilli-danda__.

C. Pithu is liked more than __Gilli-danda__.

D. __Cricket__ is liked more than football.

## Let us Do

**A. Discuss in your class and ask your friends about the vegetables they like the most. Complete the table.**

| Colours | Lady finger | Peas | Cabbage | Potato |
|---|---|---|---|---|
| Number of Children | 5 | 9 | 6 | 15 |

**B. Read the table and fill in the blanks.**

i. Most liked vegetable is __Potato__.

ii. Least liked vegetable is __Lady Finger__.

iii. __Potato__ is liked more than __Peas__.

iv. __Lady Finger__ is liked less than __Cabbage__.

**C. Ask your friends about the number of family members living in their homes. Fill in the table given below.**

i. Most families have __4__ people in their homes.

ii. The least number of people living in a home is __2__.

iii. The number of families having 4 people is __7__.

iv. The number of families having more than 4 people is __4__.

| Number of people living together | How many families |
|---|---|
| 1 People | - |
| 2 People | - |
| 3 People | 5 |
| 4 People | 7 |
| 5 People | 3 |
| 6 People | 1 |