3 Mango Treat

Let us Talk

A. Identify the birds in the picture.
Ans: Crow, Myna, Parrot, Pigeon, Sparrow and Owl

B. How many animals or birds were eating the mango in the beginning?
Ans: In the beginning only 1 animal was eating mango.

C. How many more animals or birds joined every time?
Ans: Every time 1 more bird joined to eat mango.

D. What is 1 more than 1, 1 more than 2… up to 9?
Ans: 1 more than 1 = 2, 1 more than 2 = 3, 1 more than 3 = 4, 1 more than 4 = 5,
1 more than 5 = 6, 1 more than 6 = 7, 1 more than 7 = 8, 1 more than 8 = 9

E. How many animals and birds ate the mango at the end?
Ans: At the end 9 animals and birds ate the mango.

Match the number of birds with the number of fingers.

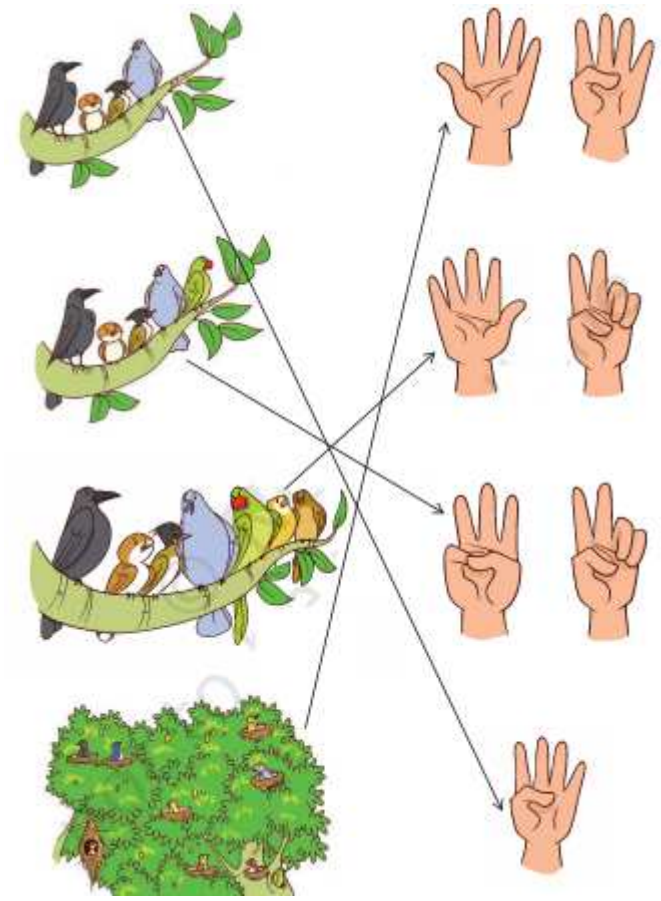

Match the fingers with correct number of dots.

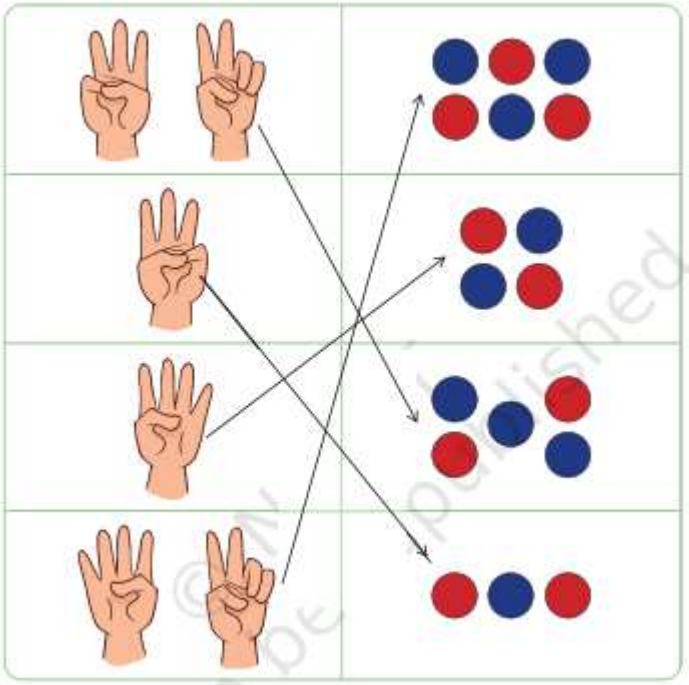

My Drawing Day

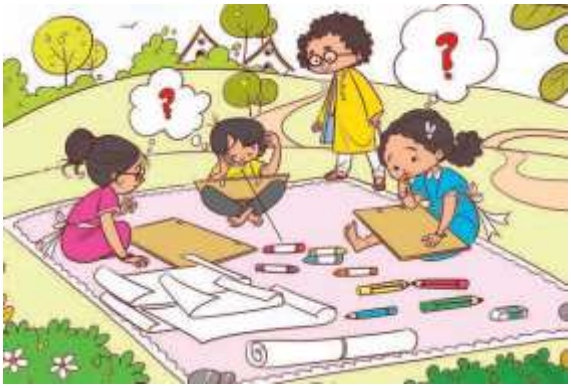

Help them to know if they have enough material. Tick ✓ more or less or equal.

Objects	More than the number of children	Less than the number of children	Same as the number of children
			✓
	✓		
	✓		
			✓
		✓	

Let us Do

A. Tick the one which is more in number.

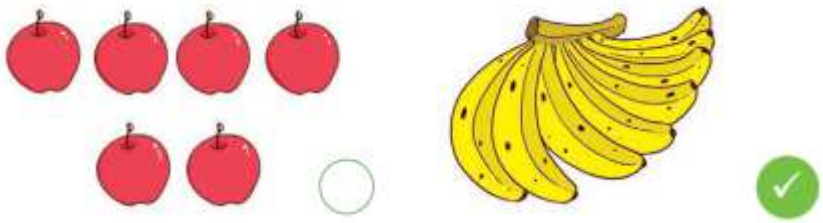

B. Tick the one which is less in number.

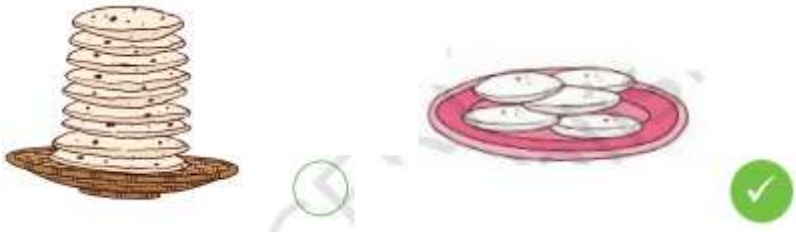

C. Tick the one which is less in number.

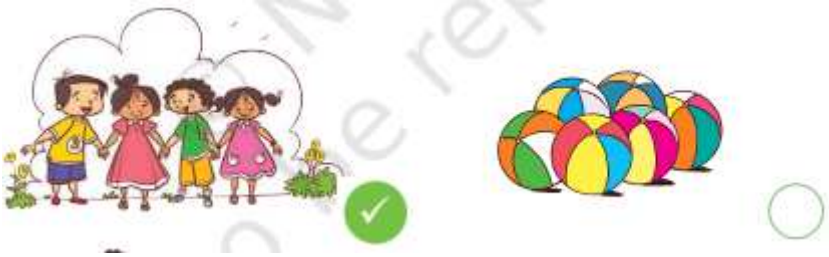

Count and Match

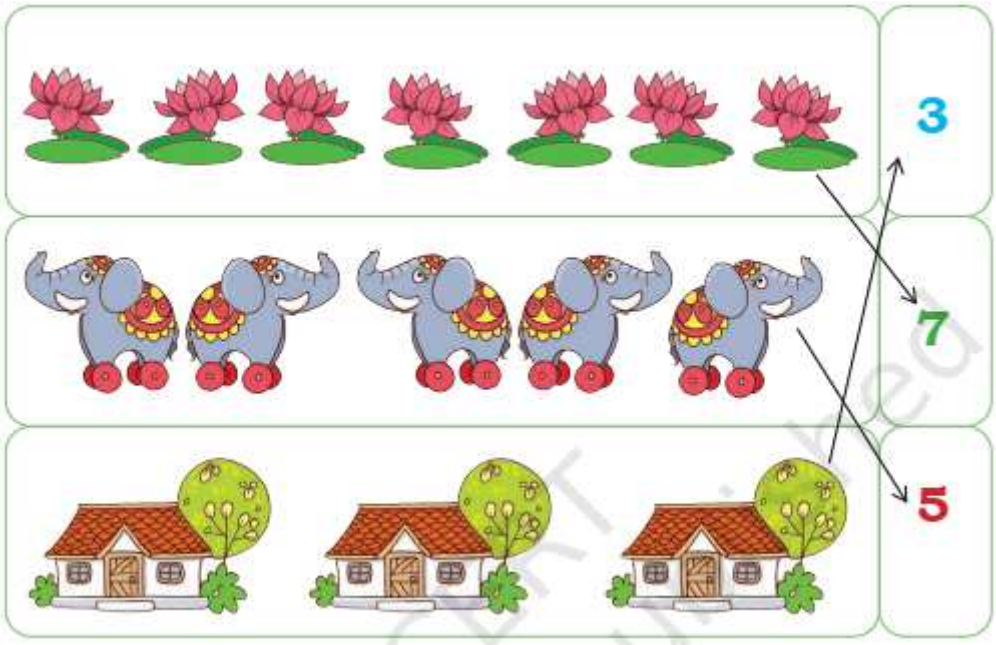

Count and Colour

A. Colour 8 stars.

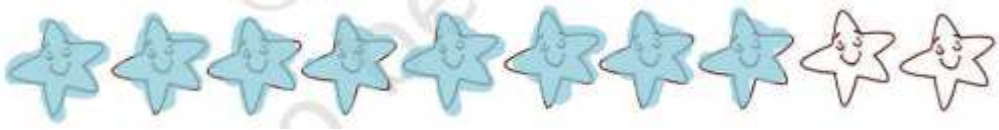

B. Colour 5 flowers.

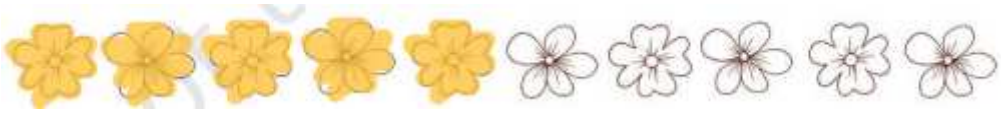

C. Colour 6 balls.

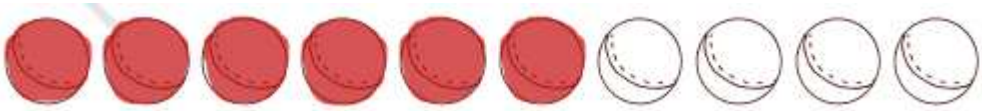

Join the Numbers in an Order

A. Draw a path from numbers 1 to 9 in the correct order. The lines should not cross each other.

i.

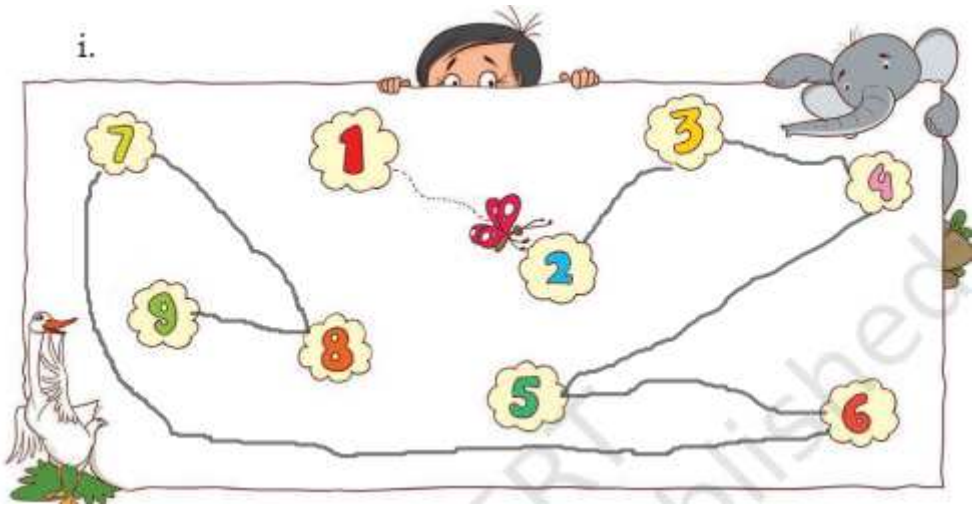

ii.

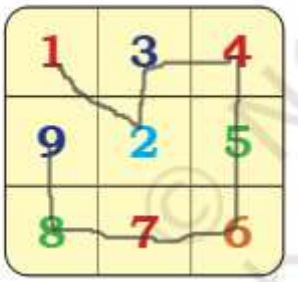

iii.

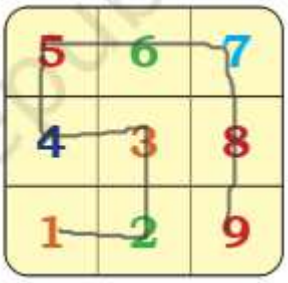

B. A naughty monkey shuffled the number cards. Write them in a correct order from the smallest to the largest.

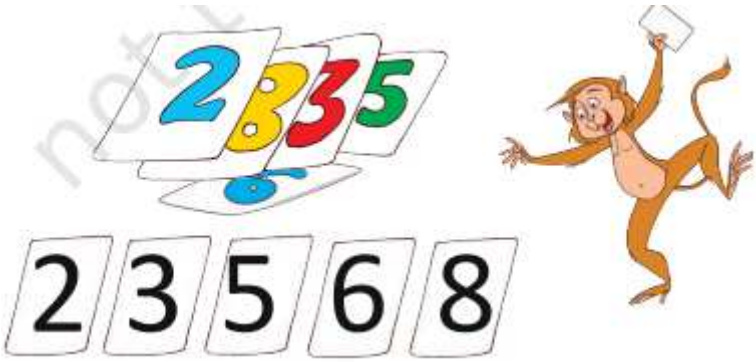

C. The cat has walked all over the worksheet. Write down the missing numbers.

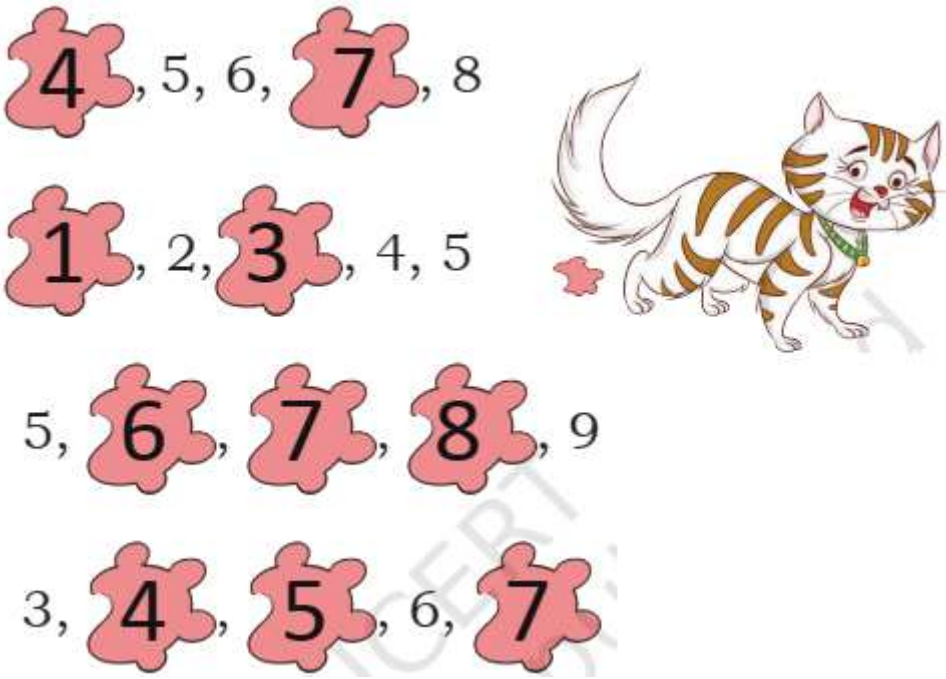

Colour the Biggest Number

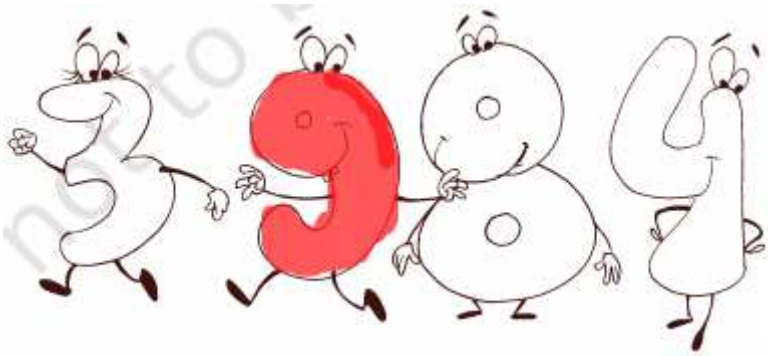

A. How many yellow boxes are there? Count and write the number.

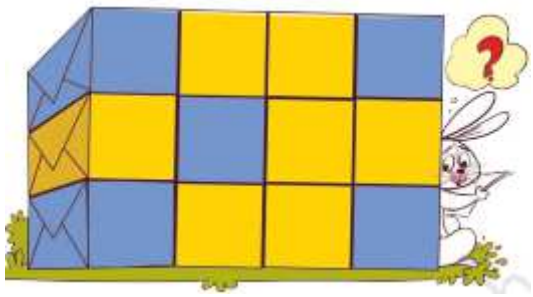

6 Yellow Boxes

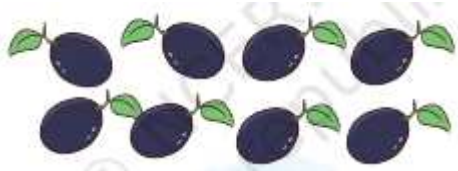

B. How many jamuns are there in the given picture?

8 Jamuns

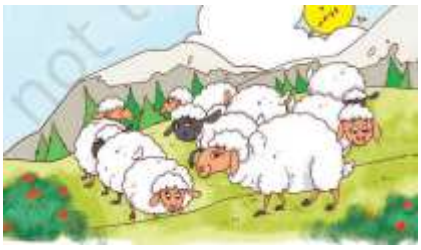

C. Write the number of sheep seen in the picture.

9 Sheep

D. Draw any 4 fruits.

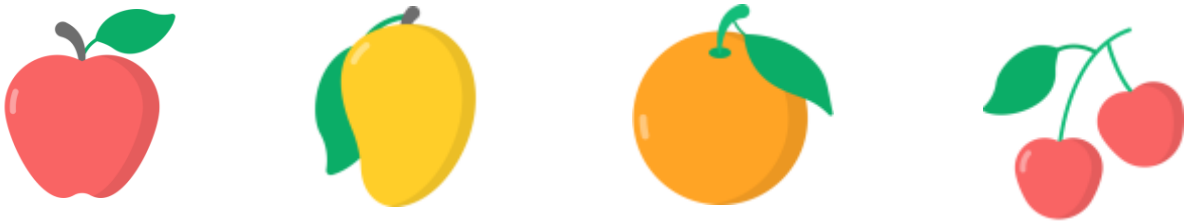

E. Which two groups together have 8 fruits? Encircle them.

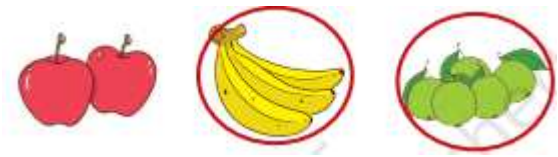

F. Which two groups together have 7 umbrellas? Encircle them.

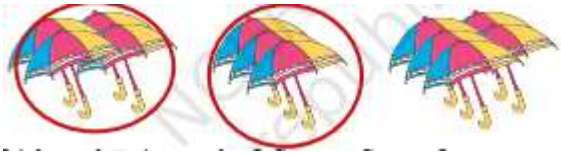